grid in 1-point perspective

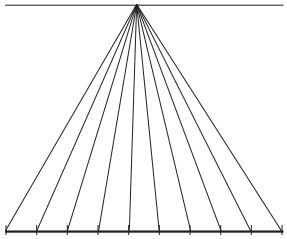

diagonal method

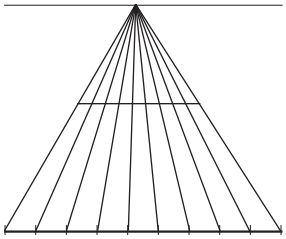

Divide the front side of a checkerboard into 8 even parts. Connect the marks with the vanishing point

Define the back side of the board with a horizontal line between the two receding lines on both sides.

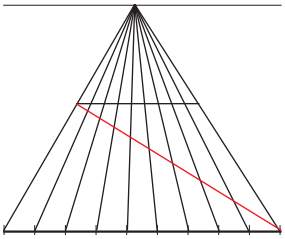

Draw a thin diagonal as shown.

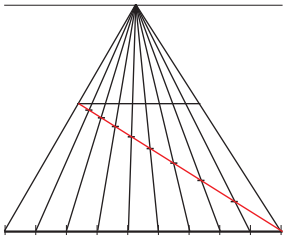

Mark where the diagonal crosses the receding lines.

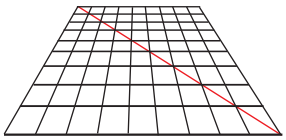

Draw horizontal lines through these marks.

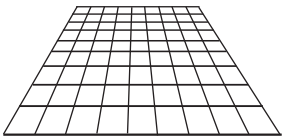

Erase the diagonal

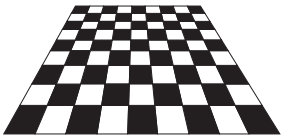

Fill in the grid.